Adding to 10 pence

Maths worksheets from youarebrainy.com

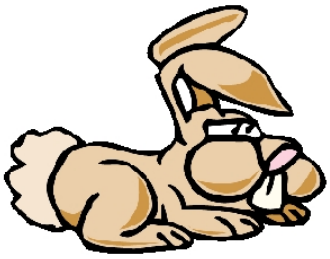

Add the 10 pence and the pennies together.

(Why not use real coins to help?)

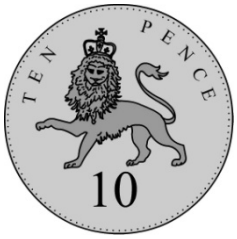

+

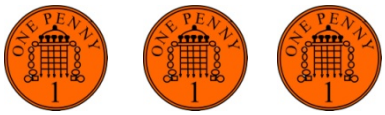

= p

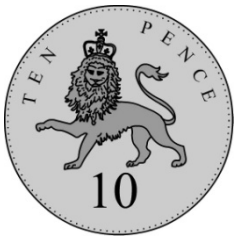

+

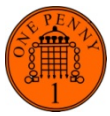

= p

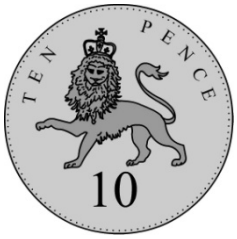

+

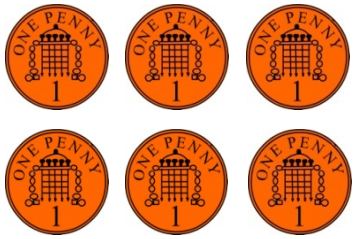

= p

Adding to 10 pence

Maths worksheets from youarebrainy.com

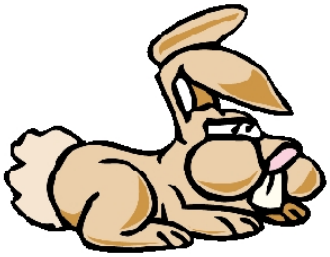

Add the 10 pence and the pennies together.

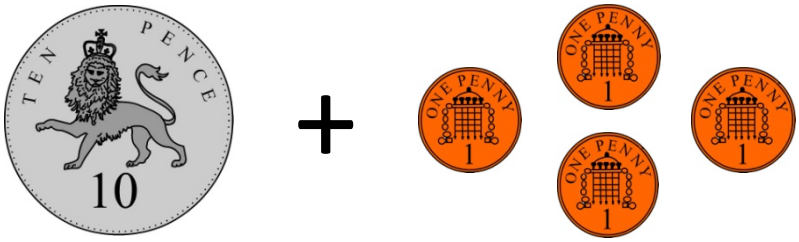

+ = p

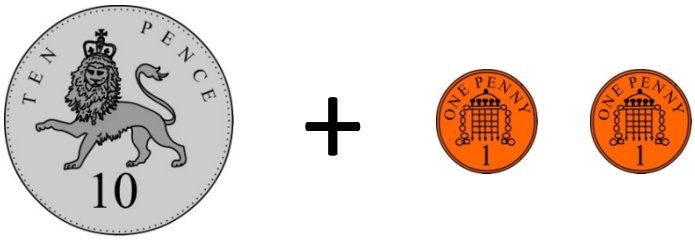

+ = p

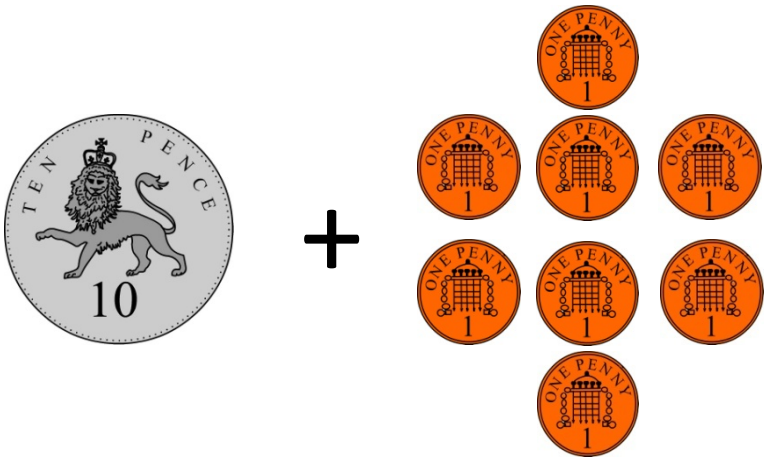

+ = p

Adding to 10 pence

Maths worksheets from youarebrainy.com

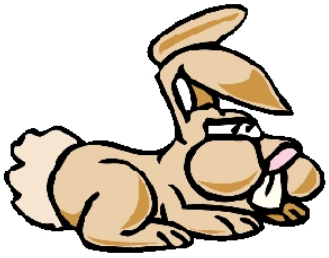

Add the 10 pence and the pennies together.

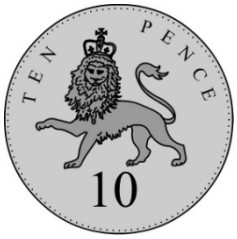

+

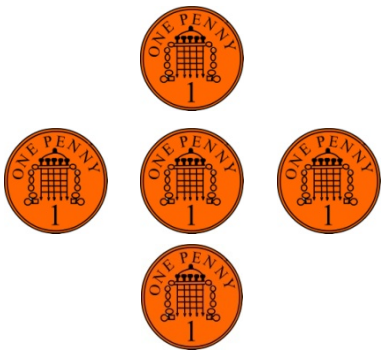

=

p

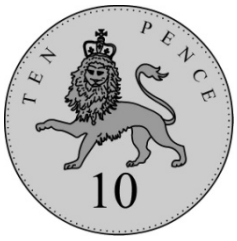

+

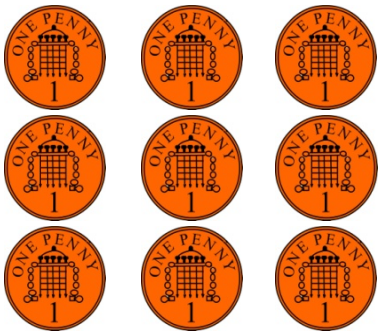

=

p

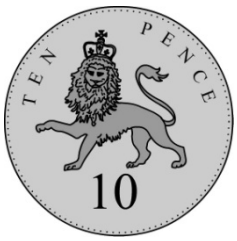

+

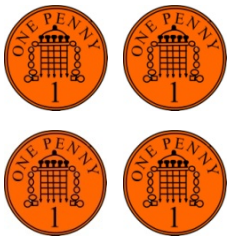

=

p

Adding to 10 pence

Maths worksheets from youarebrainy.com

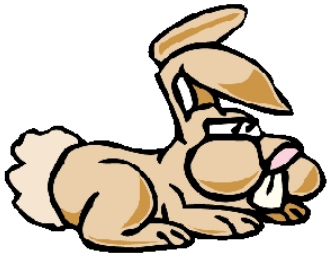

Add the 10 pence and the pennies together.

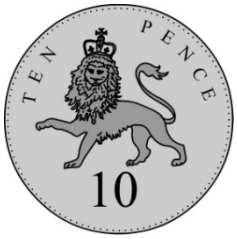

+

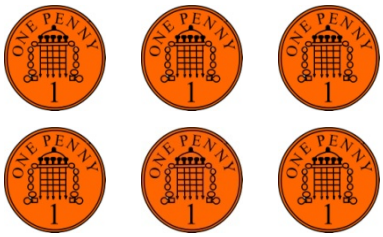

= _____ p

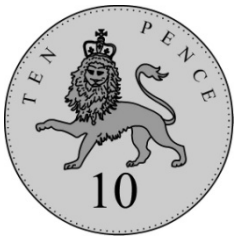

+

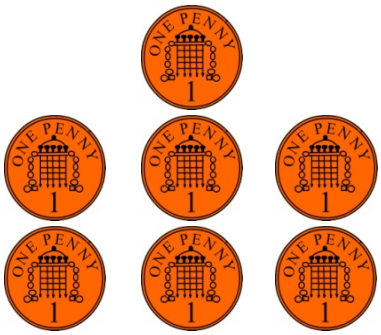

= _____ p

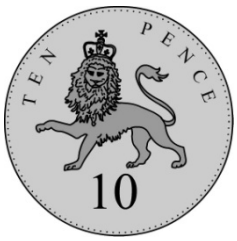

+

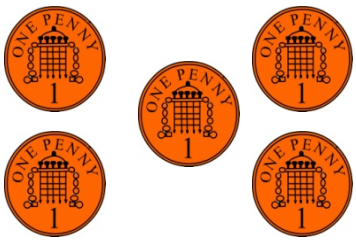

= _____ p

Answers

Page 1

13p 11p 16p

Page 2

14p 12p 18p

Page 3

15p 19p 14p

Page 4

16p 17p 15p